Name: _____ Date: _____

Student Exploration: Classifying Quadrilaterals

Vocabulary: isosceles, kite, parallelogram, quadrilateral, rectangle, rhombus, square, trapezoid

Prior Knowledge Questions (Do these BEFORE using the Gizmo.)

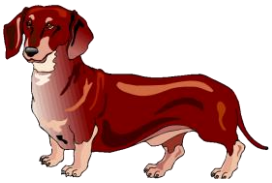

1. Kim's family just adopted a Dachshund. They already have a German Shepherd.

   A. How are the two animals the same? _____

   _____

   B. How are the two animals different? _____

   _____

2. Michael has a turtle and a hamster. What do these animals have in common with Kim's animals? _____

   _____

Gizmo Warm-up
In the *Classifying Quadrilaterals* Gizmo, you can manipulate a variety of dynamic polygons, and name them based on the conditions you put on them.

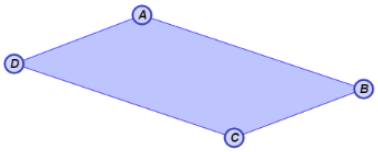

1. With **Quadrilateral** and **None** selected, drag the vertices to create several **quadrilaterals**. What seems to always be true about a quadrilateral? (Fill in the blanks below.)

   A quadrilateral is a _____ with _____ sides.

2.

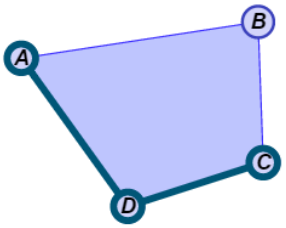

You can select **Show angle measure tool** to open a Gizmo protractor, and **Show ruler** to open a Gizmo ruler. Attach the "donuts" to points, as shown to the right.

   Create a variety of quadrilaterals. Use the Gizmo protractor to measure all angles of each quadrilateral.

   What is the sum of the angle measures of a quadrilateral? _____

Reproduction for educational use only. Public sharing or posting is prohibited. © 2019 ExploreLearning® All rights reserved

Activity A: **Classifying by traits**	Get the Gizmo ready: • Be sure **Quadrilateral** is selected.	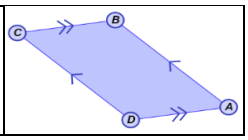

1. Under **Condition**, choose **One pair of opposite sides parallel**. Drag the vertices to see a variety of these figures.

   A. Create a quadrilateral of your choice. Sketch your quadrilateral in the space to the right.

   B. Name the pair of opposite, parallel sides. _____

   C. Turn on **Show name of shape**. What is this shape called? _____

   D. Select **Trapezoid**. Drag the vertices to experiment with the figure. What seems to always be true about a **trapezoid**? (Fill in the blanks below.)

   A trapezoid is a _____ with _____

   E. Select **Isosceles trapezoid**. Create a variety of these figures by dragging the vertices. Sketch one of them in the space to the right.

   F. When is a trapezoid **isosceles**? _____

   G. Which pairs of angles of this isosceles trapezoid appear to be congruent?

   _____ Use the Gizmo protractors to verify this.

2. Select **Quadrilateral** and **Two pairs of opposite sides parallel**. Be sure **Show name of shape** is checked.

   A. Drag the vertices around to see a variety of these figures. Sketch an example in the space to the right.

   B. Name the two pairs of parallel sides. _____

   C. What is the shape you drew above called? _____

   D. Select **Parallelogram** and drag the figure's vertices. What defines a **parallelogram**?

   A parallelogram is a _____ with _____

   E. How do you think the lengths of the parallel sides of a parallelogram compare?

   _____ Use the Gizmo rulers to check.

(Activity A continued on next page)

Reproduction for educational use only. Public sharing or posting is prohibited. © 2019 ExploreLearning® All rights reserved

Activity A (continued from previous page)

3. Be sure **Parallelogram** and **Show name of shape** are still selected.

   A. Under **Condition**, select **All sides are ≅**. Look at a variety of these figures by dragging the vertices. Sketch one figure you create to the right. What is the name of this type of figure?

   _____

   B. Select **Rhombus** and experiment with this figure. What is a **rhombus**?

   A rhombus is a _____ with _____

   C. Select **Parallelogram**. Then choose **All angles are 90°** from the **Condition** menu and drag the vertices. Sketch it to the right. What is this type of figure called?

   _____

   D. Select **Rectangle**, and vary the given figure. Describe a **rectangle** below.

   A rectangle is a _____ with _____

   E. Select **Parallelogram** and **All angles are 90° and all sides are ≅** from the dropdowns. Vary the figure. Sketch an example of it to the right. What is the name of this shape?

   _____

   F. Keep manipulating this figure in the Gizmo. What defines a **square**?

   A square is a _____ with _____

4. With **Show name of shape** still checked, select **Quadrilateral**.

   A. Under **Condition**, select **Two pairs of adjacent sides ≅**. Drag the vertices around. Sketch your shape in the space to the right. What is the name of this quadrilateral?

   _____

   B. Vary the figure by dragging its vertices. What is always true about a **kite**?

   A kite is a _____ with _____

Reproduction for educational use only. Public sharing or posting is prohibited. © 2019 ExploreLearning® All rights reserved

Activity B: **Using quadrilaterals**	Get the Gizmo ready: • Be sure **Quadrilateral** is selected, and the **Condition** chosen is **None**. • Turn on **Show name of shape**.	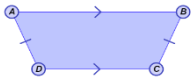

1. Fill in the first blank with *always*, *sometimes*, or *never* to form a true statement. Then explain your answer, and check each one in the Gizmo.

   A. A rhombus is _____ a rectangle.

   Explain: _____

   _____

   B. A parallelogram is _____ a square.

   Explain: _____

   _____

   C. A square is _____ a rectangle.

   Explain: _____

   _____

2. Find the value of x for each quadrilateral. Show all of your work.

   A. Each side of a square is $(x + 5)$ units long. The perimeter of the square is 52 units.

   B.

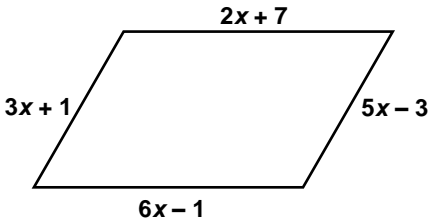

Reproduction for educational use only. Public sharing or posting is prohibited. © 2019 ExploreLearning® All rights reserved