Name: _____ Date: _____

Student Exploration: Earthquakes 1 – Recording Station

Vocabulary: body wave, earthquake, epicenter, fault, focus, P-wave, S-wave, seismic wave, seismogram, seismograph

Prior Knowledge Questions (Do these BEFORE using the Gizmo.)

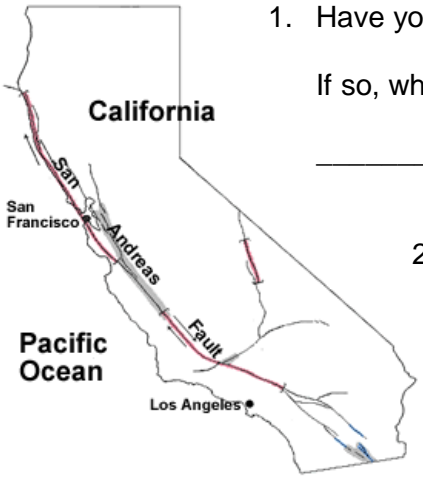

1. Have you ever experienced an **earthquake**? _____

   If so, what did it feel like? _____

   _____

2. Earthquakes are usually caused by the sudden movement of rocks along a **fault**, or fracture, in Earth's crust. The most famous fault in the U.S. is the San Andreas Fault in California.

   What major cities are located near the San Andreas Fault?

   _____

Gizmo Warm-up

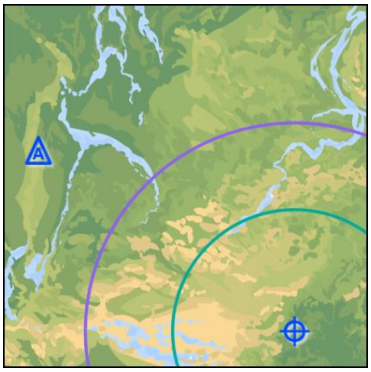

The *Earthquakes 1 – Recording Station* Gizmo simulates the **seismic waves** released by an earthquake. To begin, look at the key on the bottom left side of the Gizmo.

1. The **epicenter** of the earthquake is the point on Earth's surface closest to the **focus**, or origin, of the earthquake.

   A. What symbol represents the epicenter? _____

   B. What symbol represents the recording station? _____

2. Click **Play** (▶) and observe the seismic waves leaving the epicenter of the earthquake.

   A. What types of seismic waves are released? _____

   B. Look at the **Recording station detector** on the upper left side of the Gizmo. What happens when the seismic waves hit the recording station?

   _____

Reproduction for educational use only. Public sharing or posting is prohibited. © 2019 ExploreLearning® All rights reserved

Activity A: **Reading a seismogram**	Get the Gizmo ready: • Click **Reset** ( ). • Check that the **Distance from the station to the center of earthquake** is 860 km.	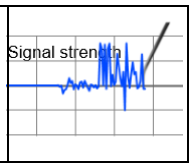

Introduction: An earthquake releases an enormous amount of energy, which passes through Earth's interior in the form of **body waves**. There are two types of body waves: **P-waves** (primary waves) and **S-waves** (secondary waves).

Scientists study earthquakes with the aid of an instrument called a **seismograph**. When seismic waves reach the seismograph, a graphical record, or **seismogram**, is produced.

Question: How are P- and S-waves shown on a seismogram?

1. Observe: Click **Play**, and then click **Pause** ( ) after the purple P-wave hits the station.

   A. Look at the upper right corner of the seismogram. At what time did the P-wave hit?

   _____

   B. What is shown on the seismogram at this time? _____

2. Observe: Click **Play**, and then click **Pause** after the green S-wave hits the station.

   A. At what time did the S-wave hit? _____

   B. What is shown on the seismogram at this time? _____

3. Describe: Click **Play** and wait for the vibrations to stop. Suppose you were at the recording station when the earthquake hit. Based on the pattern of waves on the seismogram, what did you experience during the earthquake?

   _____

   _____

   _____

4. Explore: Click **Reset**, and drag the recording station closer to the epicenter. Click **Play**.

   A. How does this seismogram differ from the one you first investigated? _____

   _____

   B. What would this earthquake feel like? _____

   _____

Reproduction for educational use only. Public sharing or posting is prohibited. © 2019 ExploreLearning® All rights reserved

Activity B: **Distance to the epicenter**	Get the Gizmo ready: • Click **Reset**. • Place the recording station 300 km from the epicenter. (Does not have to be exact.)	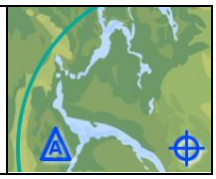

Question: How can you determine how far you are from the center of an earthquake?

1. Observe: Click **Play**, and observe the P- and S-waves. Which waves are faster? _____

2.

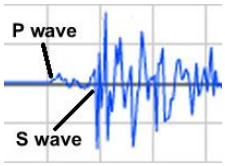

Measure: Wait until the seismogram is complete. Turn on **Show time probe**. Place the left (green) probe on the first P-wave, and the right (blue) probe on the first S-wave. (See example at right.)

   What is the **Time difference** (Δt) between the P- and S-waves? _____

3. Predict: How do you think the time difference between the first P-wave and the first S-wave will change as the distance to the epicenter increases? _____

   _____

4. Gather data: Place the recording station at each of the following distances to the epicenter. (Does not need to be exact.) Measure the P- and S-wave time difference (Δt) on the seismogram at each distance, and record the values in the table on the left.

Distance (km)	**Δt (s)**
100	
200	
400	
600	
800	
1000	

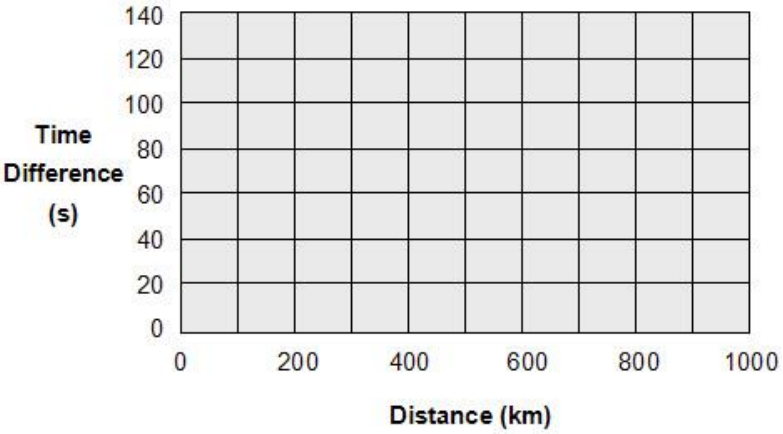

5. Make a graph: Plot your data on the graph to the right of the data table. Draw a line to connect the points in order. What does this graph show? _____

   _____

(Activity B continued on next page)

Reproduction for educational use only. Public sharing or posting is prohibited. © 2019 ExploreLearning® All rights reserved

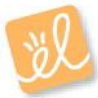

Activity B (continued from previous page)

6. Draw conclusions: How does the time difference (Δt) between the first P-wave and the first S-wave relate to the distance to the epicenter? _____

_____

7. Apply: Suppose a recording station was located 500 km from the epicenter. What will be the time difference (Δt) between the first P-wave and the first S-wave? _____

Check your answer using the Gizmo. Were you correct? _____

8. Practice: On each of the seismograms below, label the first P-wave and the first S-wave. Estimate the time difference (Δt), and then use your graph to find the distance to the epicenter. (As in the Gizmo, each vertical line represents 50 seconds.)

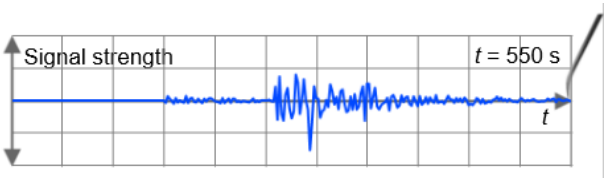

Δt: _____ Distance: _____

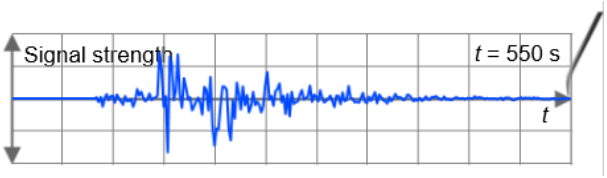

Δt: _____ Distance: _____

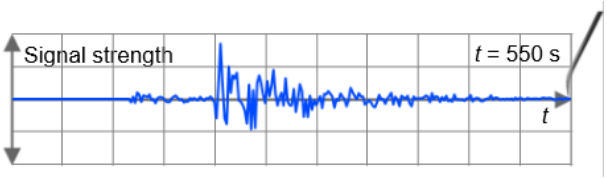

Δt: _____ Distance: _____

Reproduction for educational use only. Public sharing or posting is prohibited. © 2019 ExploreLearning® All rights reserved