Name: _____ Date: _____

Student Exploration: Rainfall and Bird Beaks

Vocabulary: adaptation, beak depth, directional selection, drought, evolution, natural selection, range, stabilizing selection

Prior Knowledge Questions (Do these BEFORE using the Gizmo.)

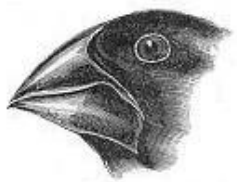

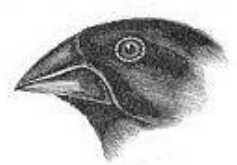

During the voyage of the HMS *Beagle* (1831–1836), the young Charles Darwin collected several species of finches from the Galápagos Islands. Two of Darwin's finches are shown below.

Geospiza magnirostris

1. Which species do you think is best adapted to a diet of small, delicate seeds? Explain why you think so.

   _____

   _____

Geospiza fortis

2. Which species do you think is best adapted to a diet of large, tough-to-crack seeds? Explain.

   _____

   _____

Gizmo Warm-up
Darwin's finches are one of many types of animals on the Galápagos Islands that have unique **adaptations**, or traits that help an organism survive in its environment. The *Rainfall and Bird Beaks* Gizmo™ allows you to explore how rainfall influences the range of beak shapes found in a single finch species.

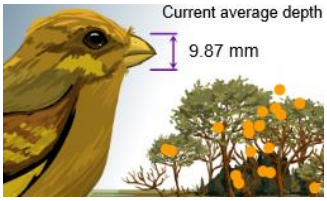

1. The **beak depth** of a finch is the distance from the top of the beak to the bottom, as shown.

   A. What is the current average beak depth in the Gizmo? _____

   B. Select the HISTOGRAM tab. Do all the finches have the same beak depth? _____

2. Click **Play** (▶) and let the simulation play for five years with average rainfall (10 inches/yr). Select the GRAPH tab and view the **Finches vs time** and **Beak depth vs time** graphs.

   A. How does the finch population change? _____

   B. Does the beak depth change significantly? _____

Reproduction for educational use only. Public sharing or posting is prohibited. © 2014 ExploreLearning® All rights reserved

Activity A: **Normal years**	Get the Gizmo ready: • Click **Reset** ( ).	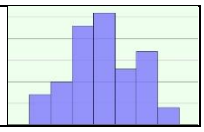

Introduction: The Galápagos Islands are very dry, with an average rainfall on some islands of only five inches per year. The amount of rainfall has a large impact on the abundance and types of seeds that are available to be eaten by finches. In the process of **natural selection**, only the finches that are best adapted to the available seed types survive and have offspring.

Question: How is the finch population affected by a period of average rainfall?

1. Observe: With the **Rain** sliders set to 10 inches, click **Play**, and then **Pause** ( ) after one year has passed. Select the TABLE tab and look at the **Month** and **Finches** columns.

   A. How did the finch population change over the course of one year? _____

   _____

   B. The finches have their young during the rainy season. Based on the table, which part of the year do you think is the rainy season? _____

2. Analyze: Click **Reset**, and choose the HISTOGRAM tab. The bars represent the numbers of finches that have different beak depths. The **range** of beak depths is equal to the difference between the largest and smallest beaks.

   A. What is the average beak depth of the current finch population? _____

   B. What is the range in beak depths in the population? _____

   C. Do most of the finches have beak depths near the lower extreme, the middle, or the higher extreme of the range? _____

3. Experiment: Click **Play**, and observe the histogram as the simulation plays for five years.

   A. What is the average beak depth now? _____

   B. What is the current range of beak depths? _____

   C. Based on what you have seen, are finches with very small, medium, or very large beaks most likely to survive in times of normal rainfall? Justify your answer.

   _____

   _____

   _____

Reproduction for educational use only. Public sharing or posting is prohibited. © 2014 ExploreLearning® All rights reserved

Activity B: **Drought**	Get the Gizmo ready: • Click **Reset**.	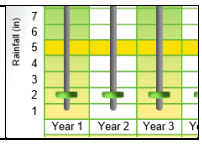

Introduction: In years of extreme **drought**, Galápagos plants don't produce new seeds. The small, delicate seeds get eaten up quickly, leaving behind only the largest, toughest seeds.

Question: How does drought affect the finch population and average beak depth?

1. Form hypothesis: What type of beak do you think will be best for finding food in a drought?

   _____

2. Predict: Select the HISTOGRAM tab. On the left side below, sketch the current histogram and list the average beak depth and range of beak depths. On the right side, sketch what you think the histogram will look like after five years of drought. Explain your prediction.

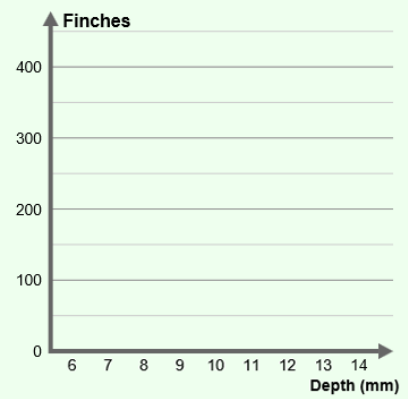

Initial beak depths

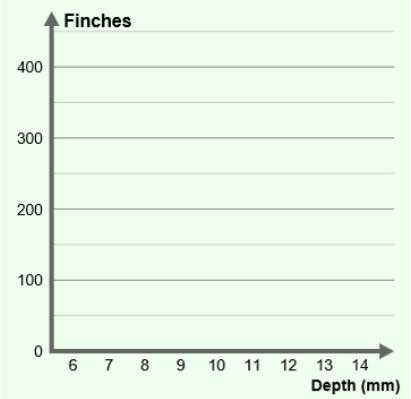

Beak depths after 5 years (predicted)

Initial number of finches: _____

Initial average depth: _____

Initial range of beak depths: _____

Explanation: _____

_____

_____

3. Experiment: Use the sliders to set the **Rain** to 2 inches for each of the five years in the simulation. Click **Play**, and wait for five years. Observe the beak of the finch.

   A. How does the beak depth change over time? _____

   B. What is the final average beak depth? _____

   C. What is the final range of beak depths? _____

(Activity B continued on next page)

Reproduction for educational use only. Public sharing or posting is prohibited. © 2014 ExploreLearning® All rights reserved

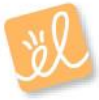

Activity B (continued from previous page)

4. Describe: Compare the final histogram to the initial histogram. How have the finches been affected by drought? Describe at least two changes that you notice.

_____

_____

5. Analyze: Was the increase in the average beak depth caused by an increase in large-beaked finches or a decline in small-beaked finches? Explain your answer.

_____

_____

_____

6. Draw conclusions: What do you think caused the changes in the finch population and average beak size during the drought?

_____

_____

_____

7. Interpret: **Directional selection** occurs when individuals at one end of a range are more likely to survive than intermediate individuals or individuals at the opposite end of the range. **Stabilizing selection** occurs when intermediate individuals are the most likely to survive.

   Is directional selection, stabilizing selection, or both operating in this example? Explain.

_____

_____

_____

8. Think and discuss: **Evolution** is the process by which populations of organisms can change over time. How is directional selection related to evolution?

_____

_____

_____

Reproduction for educational use only. Public sharing or posting is prohibited. © 2014 ExploreLearning® All rights reserved

Activity C: **Rainy days**	Get the Gizmo ready: • Click **Reset**.	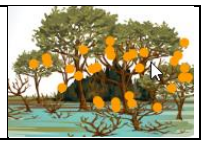

Introduction: In years of abundant rainfall, there can be 20 inches or more of rain. In these years, plants produce an enormous number and variety of seeds.

Question: How does plentiful rainfall affect the finch population and average beak depth?

1. Form hypothesis: What beak shape do you think will be best for finding food in a period of abundant rainfall? _____

2. Predict: Select the HISTOGRAM tab. On the left side, sketch the current histogram and list the average beak depth and range of beak depths. On the right side, sketch what you think the histogram will look like after five years of abundant rain. Explain your prediction.

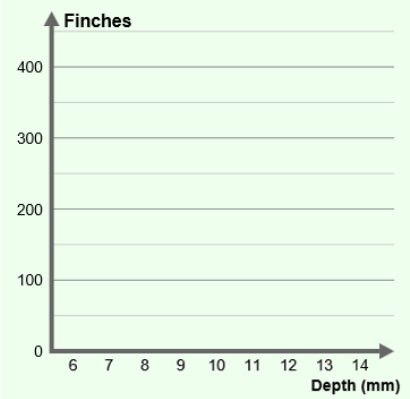

Initial beak depths

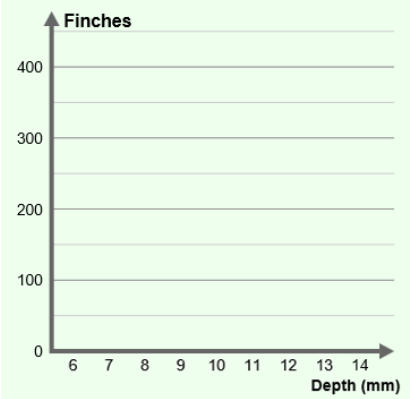

Beak depths after 5 years (predicted)

Initial number of finches: _____

Initial average depth: _____

Initial range of beak depths: _____

Explanation: _____

_____

_____

3. Experiment: Click **Reset**. Use the sliders to set the **Rain** to 20 inches for each of the five years in the simulation. Click **Play**, and wait for five years. Observe the beak of the finch.

   A. How does the beak depth change over time? _____

   B. What is the final average beak depth? _____

   C. What is the final range of beak depths? _____

(Activity C continued on next page)

Reproduction for educational use only. Public sharing or posting is prohibited. © 2014 ExploreLearning® All rights reserved

Activity C (continued from previous page)

4. Describe: Compare the final histogram to the initial histogram. How have the finches been affected by abundant rain? Describe at least two changes that you notice.

   _____

   _____

5. Analyze: Was the decrease in the average beak depth caused by an increase in small-beaked finches or a decline in large-beaked finches? Explain your answer.

   _____

   _____

   _____

6. Draw conclusions: What do you think caused the changes in finch population and average beak size during the period of abundant rain?

   _____

   _____

   _____

7. Extend your thinking: Most scientists think that a small group of finches colonized the Galápagos Islands thousands of years ago. They would have been the only seed-eating birds on the islands. Suppose one island was very dry and another had plentiful rainfall.

   A. How would the finch populations on these islands change over time? _____

   _____

   _____

   _____

   B. What might happen to the finch populations after millions of years? _____

   _____

   _____

   _____

Reproduction for educational use only. Public sharing or posting is prohibited. © 2014 ExploreLearning® All rights reserved